Number Bonds of 100

Use known number facts to fill in the missing numbers on these bar models.

1.

100	
33	

2.

100	
	25

3.

100	
41	

4.

100	
	50

5.

100	
	7

6.

100	
30	

7.

100	
	45

8.

100	
10	

9.

100	
75	

10.

100	
72	

Number Bonds of 100

Use known number facts to fill in the missing numbers on these bar models.

1.

	67

2.

	25

3.

	59

4.

	50

5.

	7

6.

30	

7.

	45

8.

10	

9.

75	

10.

	28

Number Bonds of 100

Use known number facts to fill in the missing numbers on these bar models.

1.

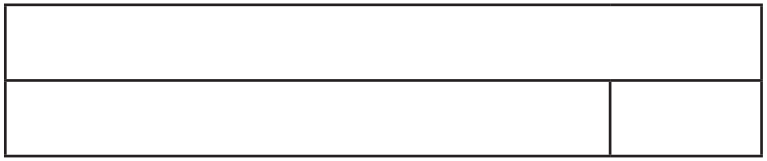

2.

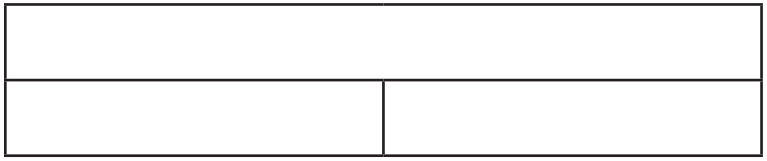

3.

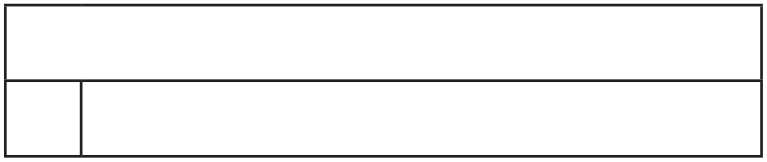

4.

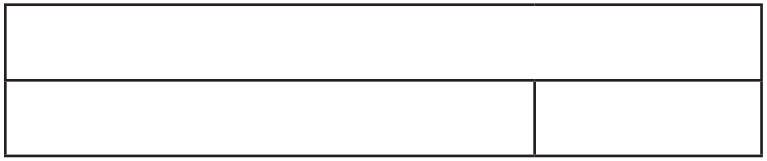

5.

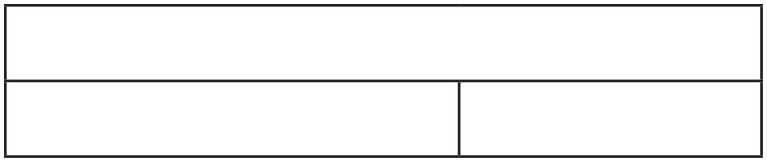

6.

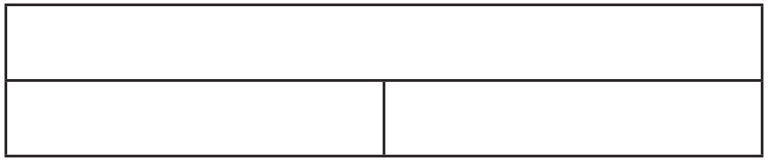

7.

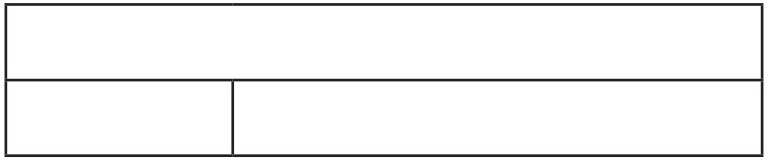

8.

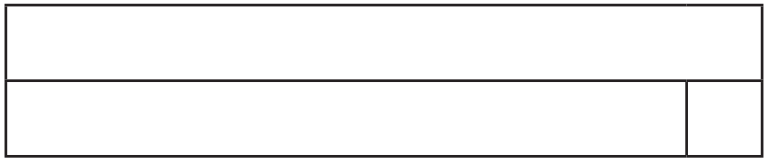

9.

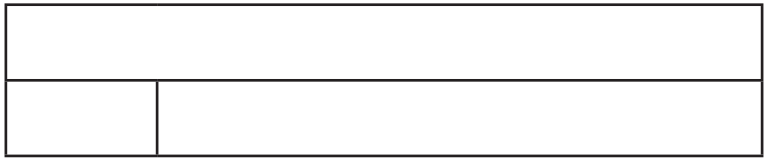

10.

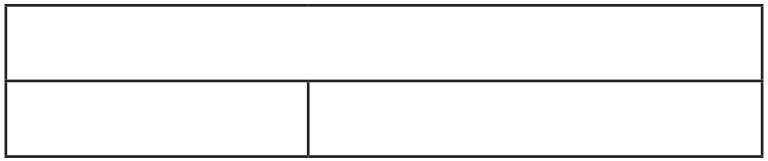

Number Bonds of 100 **Answers**

1.

100	
33	67

2.

100	
75	25

3.

100	
41	59

4.

100	
50	50

5.

100	
93	7

6.

100	
30	70

7.

100	
55	45

8.

100	
10	90

9.

100	
75	25

10.

100	
72	28