Number Bonds of 20

Use known number facts to fill in the missing numbers on these bar models.

1.

20	
	8

2.

20	
15	

3.

20	
	13

4.

20	
10	

5.

20	
	3

6.

20	
	6

7.

20	
11	

8.

20	
1	

9.

20	
	16

10.

20	
	2

Number Bonds of 20

Use known number facts to fill in the missing numbers on these bar models.

1.

	8

2.

15	

3.

	13

4.

20	

5.

	3

6.

	6

7.

11	

8.

1	

9.

4	

10.

20	
	2

Number Bonds of 20

Use known number facts to fill in the missing numbers on these bar models.

1.

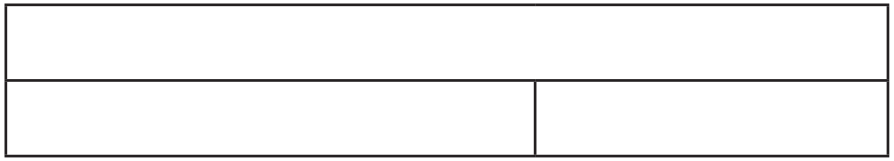

2.

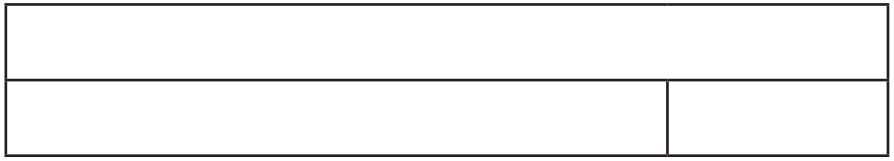

3.

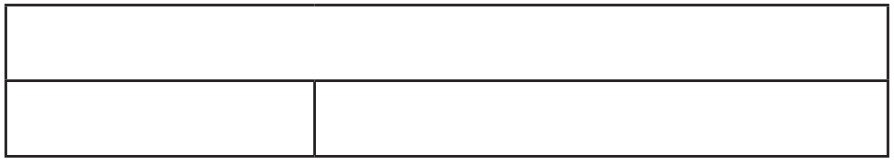

4.

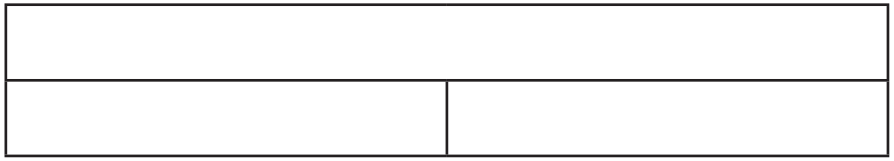

5.

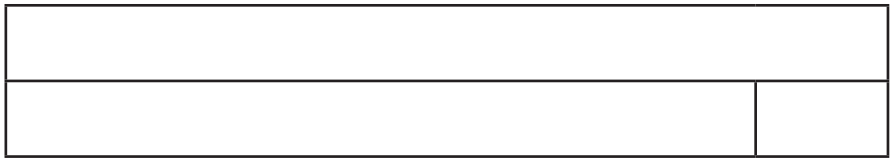

6.

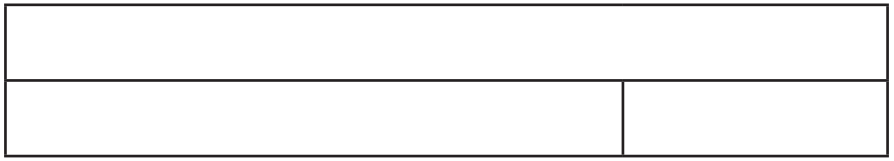

7.

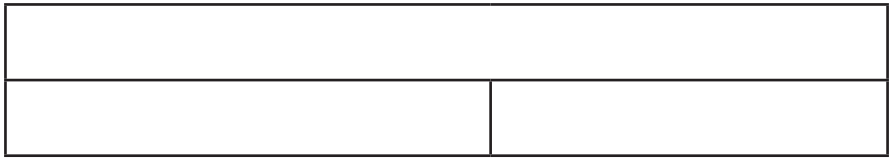

8.

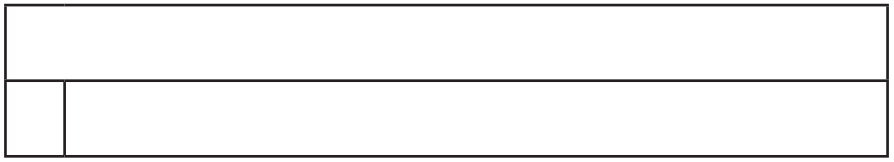

9.

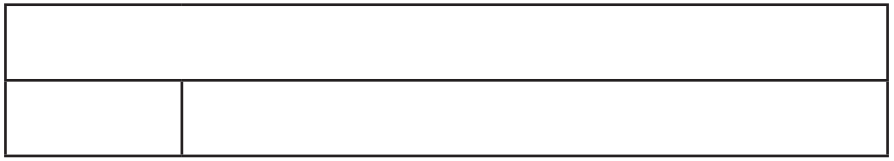

10.

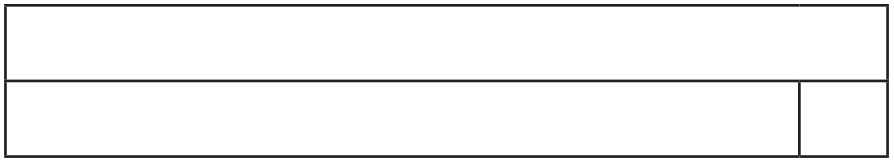

Number Bonds of 20 **Answers**

1.

20	
12	**8**

2.

20	
15	**5**

3.

20	
7	**13**

4.

20	
10	**10**

5.

20	
17	**3**

6.

20	
14	**6**

7.

20	
11	**9**

8.

20	
1	**19**

9.

20	
4	**16**

10.

20	
18	**2**